Polar Regions I Spy and Add to 20

Count the number of each type of polar-themed picture needed in the addition number sentence. Write the numbers in the boxes to create and then solve an addition number sentence.

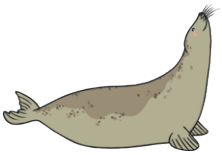 ☐ + 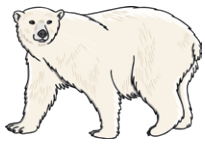 ☐ = ☐

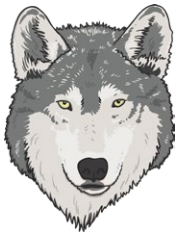 ☐ + 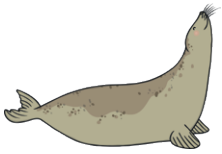 ☐ = ☐

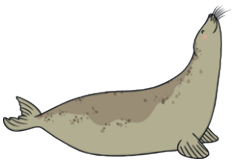 ☐ + 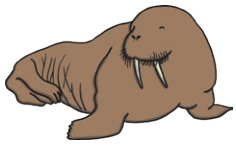 ☐ = ☐

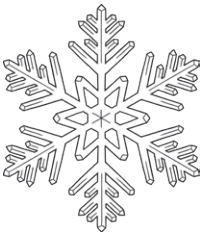 ☐ + 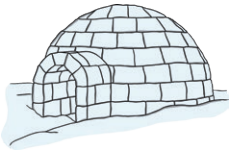 ☐ = ☐

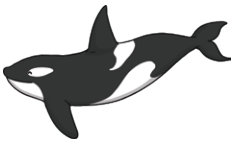 ☐ + 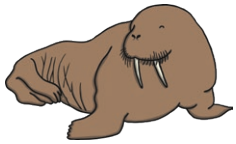 ☐ = ☐