Maths: Reading and writing Numbers as words and Numerals 5/1/20

Fill in the missing spaces, the representation shows the number as base ten. The first has been done for you.

Numerals	Words	Representation
285	Two hundred and eighty-five	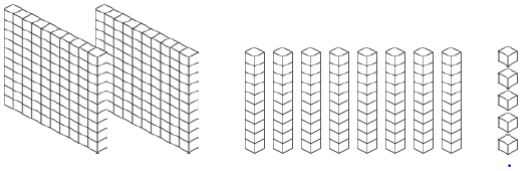
	Six hundred and twenty-nine	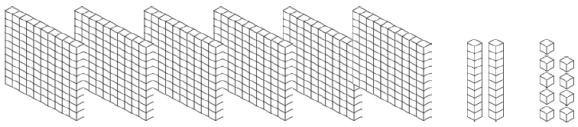
		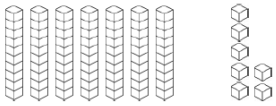
372		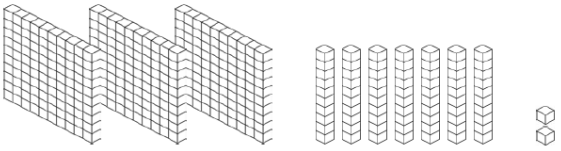
		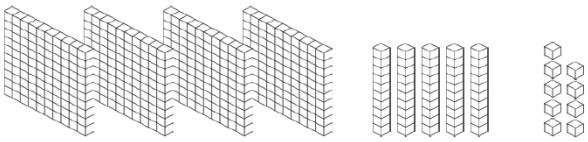