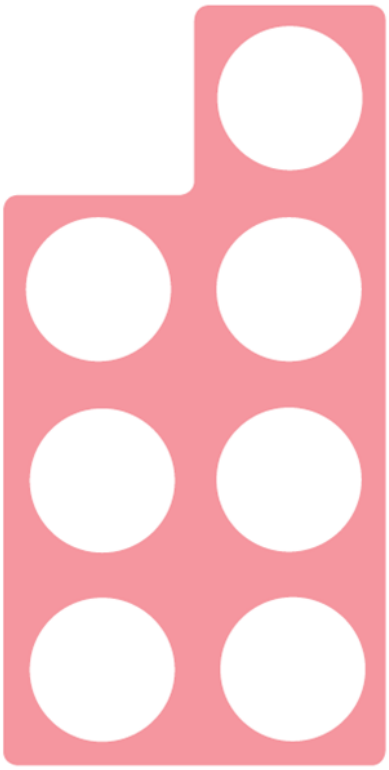

7 – 2 =

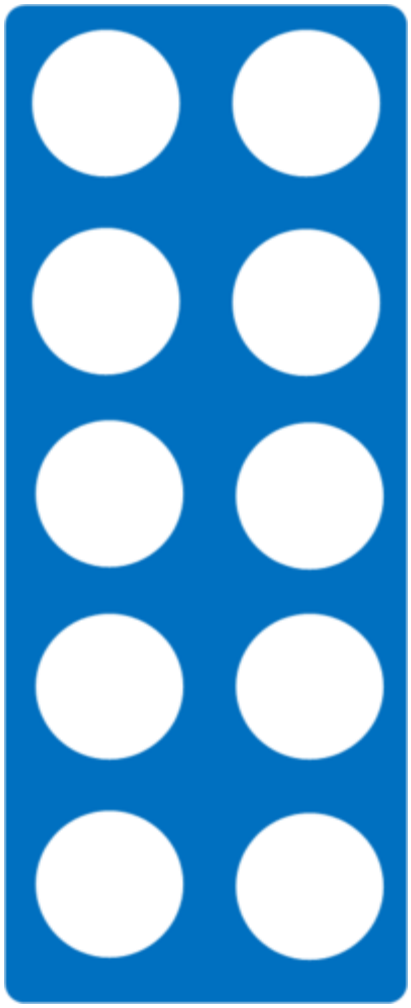

10 – 6 =

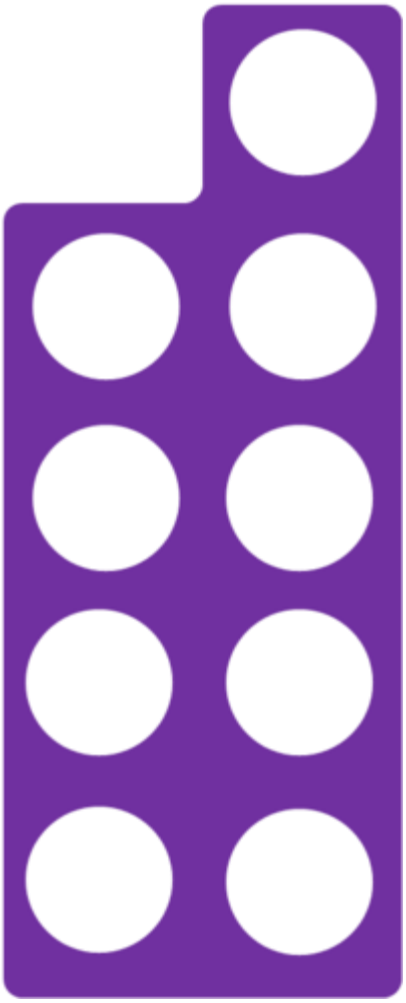

9 – 5 =

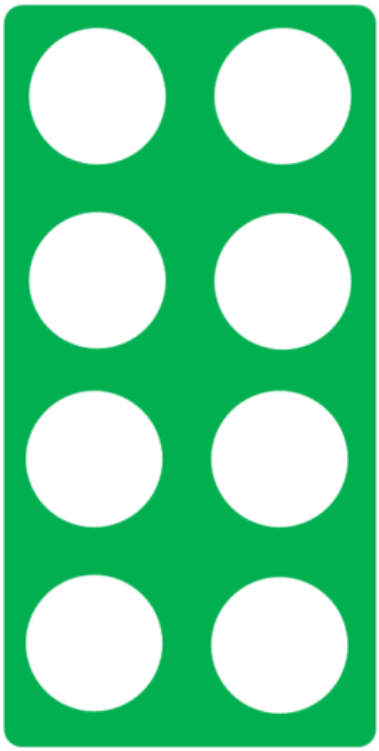

8 – 3 =

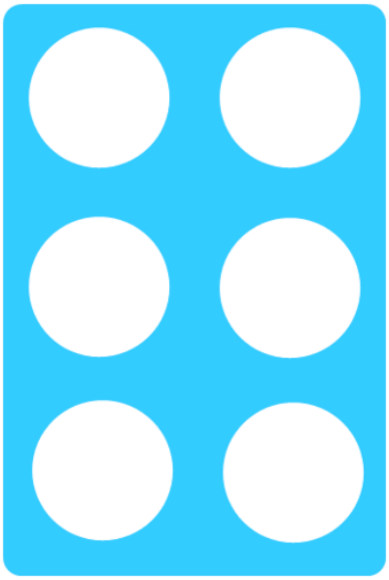

6 – 4 =

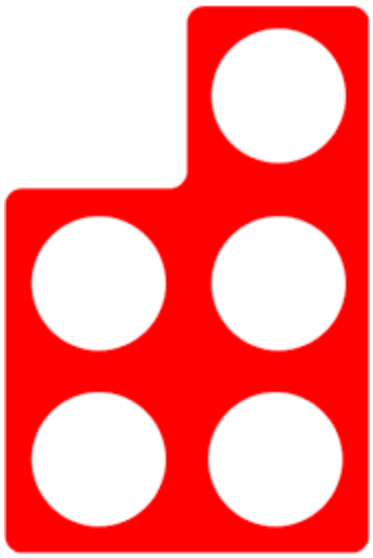

5 – 3 =

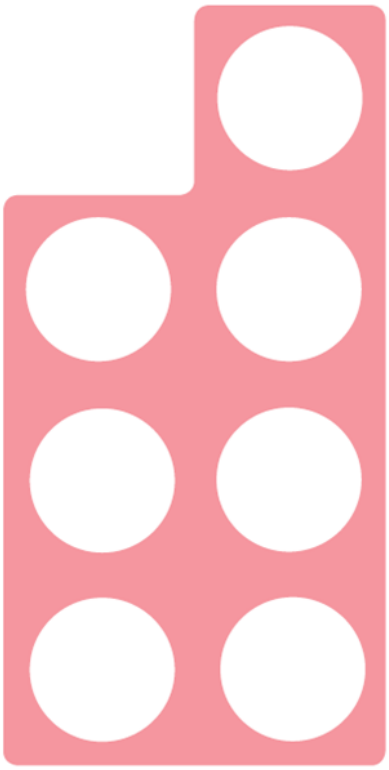

7 – ☐ = ☐

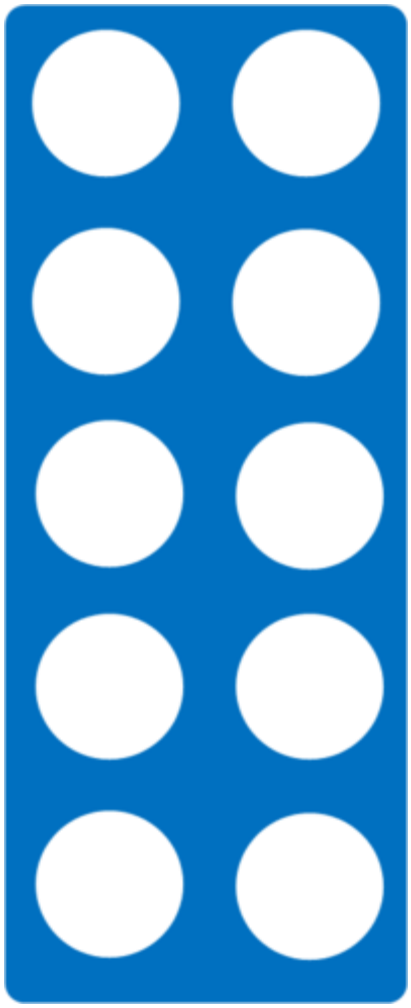

10 – ☐ = ☐

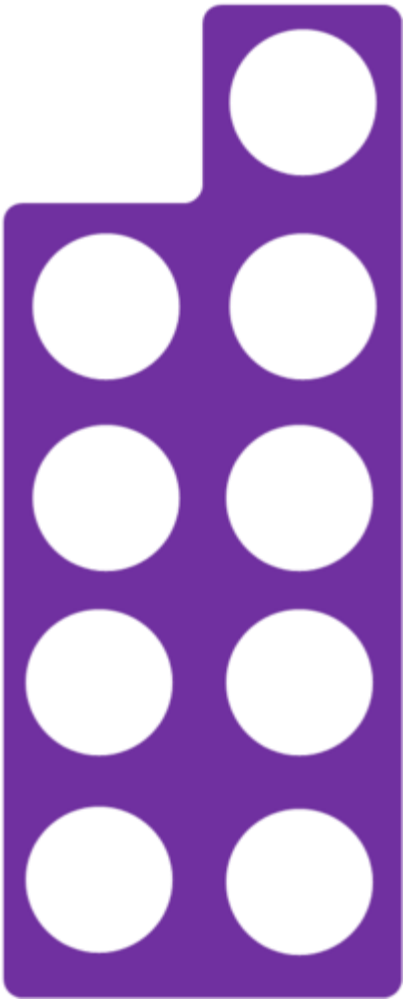

9 – ☐ = ☐

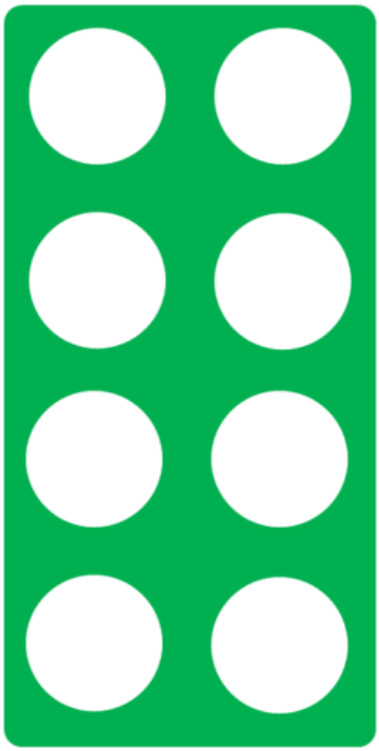

8 – ☐ = ☐

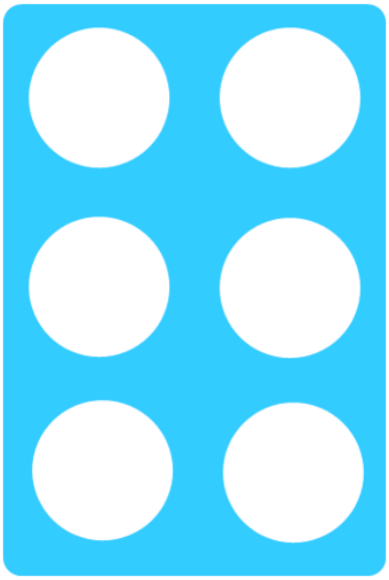

6 – ☐ = ☐

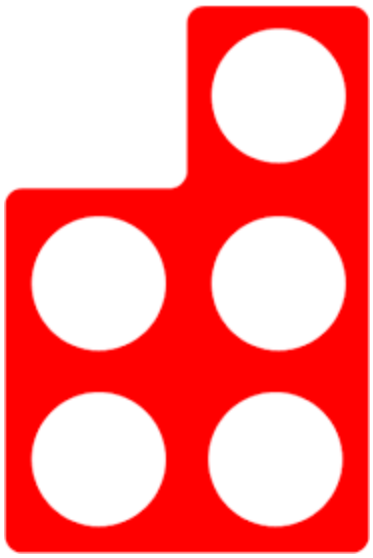

5 – ☐ = ☐